TECNOLOGÍA Y DIGITALIZACIÓN 2ºESO

CUADERNO DE DIBUJO. LÁMINAS DE AMPLIACIÓN.

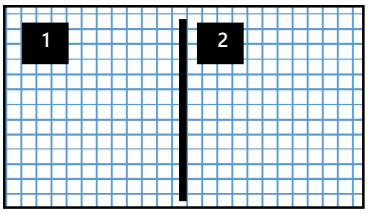

VISTAS:

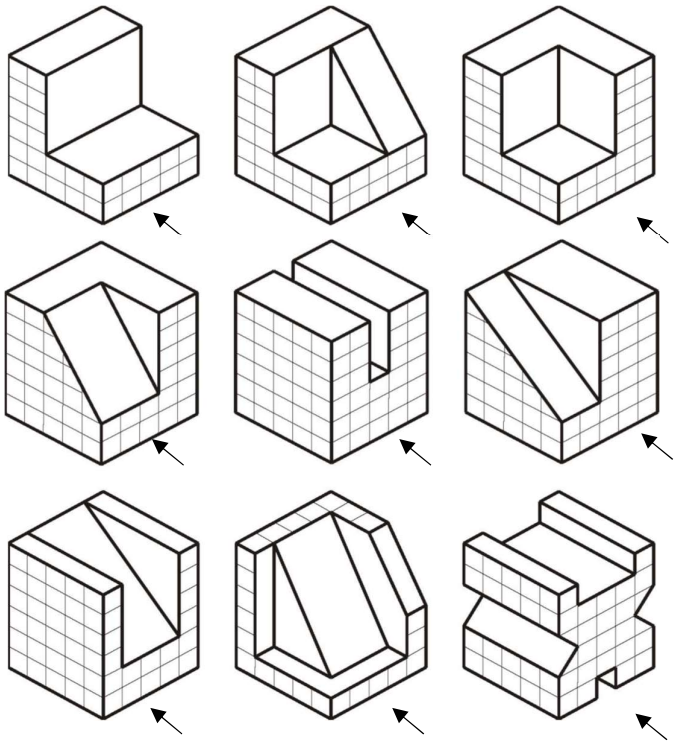

RECORTA ESTAS FIGURAS, PEGA DOS EN CADA HOJA DE CUADERNO (COMO APARECE EN EL DIBUJO DE LA DERECHA) Y DIBUJA SUS VISTAS. UTILIZARÁS CINCO HOJAS.

ISOMÉTRICA:

RECORTA LAS FIGURAS Y DIBUJA LA ISOMÉTRICA EN LA PLANTILLA (HAZ COPIAS DE LA TRAMA PARA TENER MÁS INTENTOS).

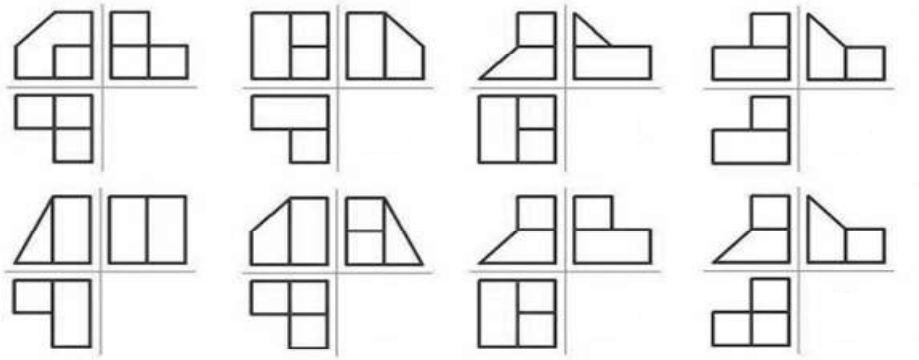

VISTAS PARA SEGUIR PRACTICANDO EN CASA:

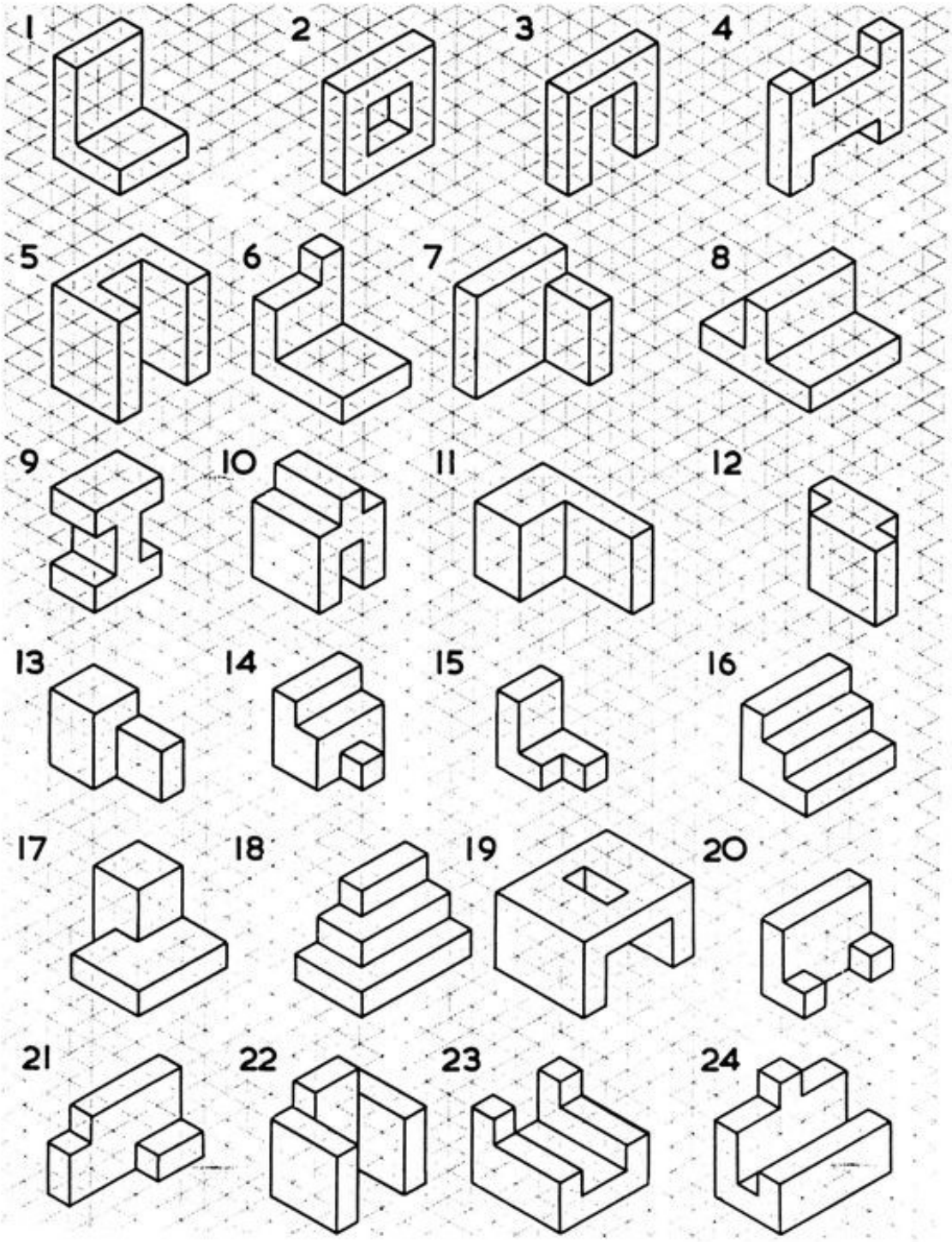

ISOMÉTRICAS PARA SEGUIR PRACTICANDO EN CASA:

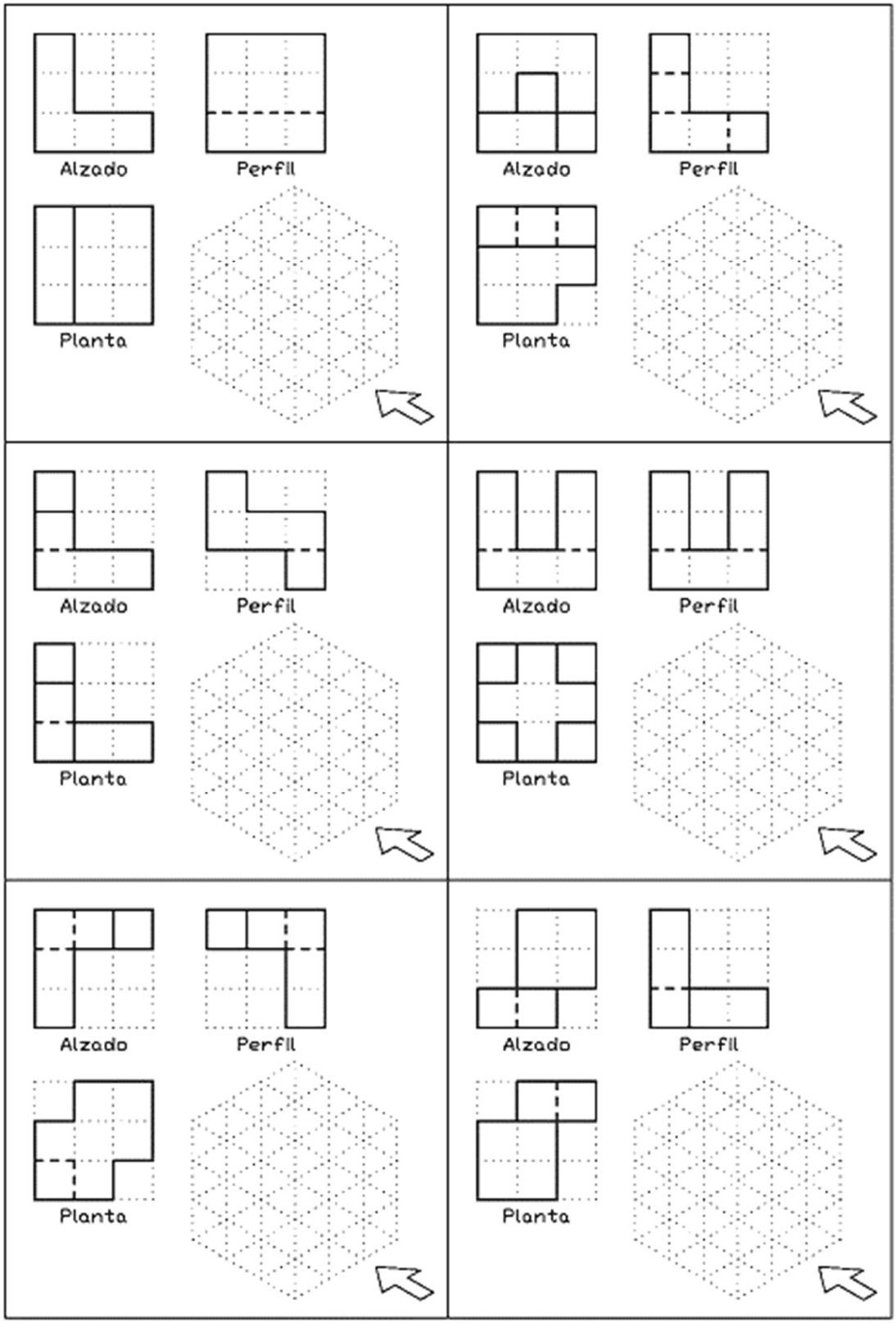

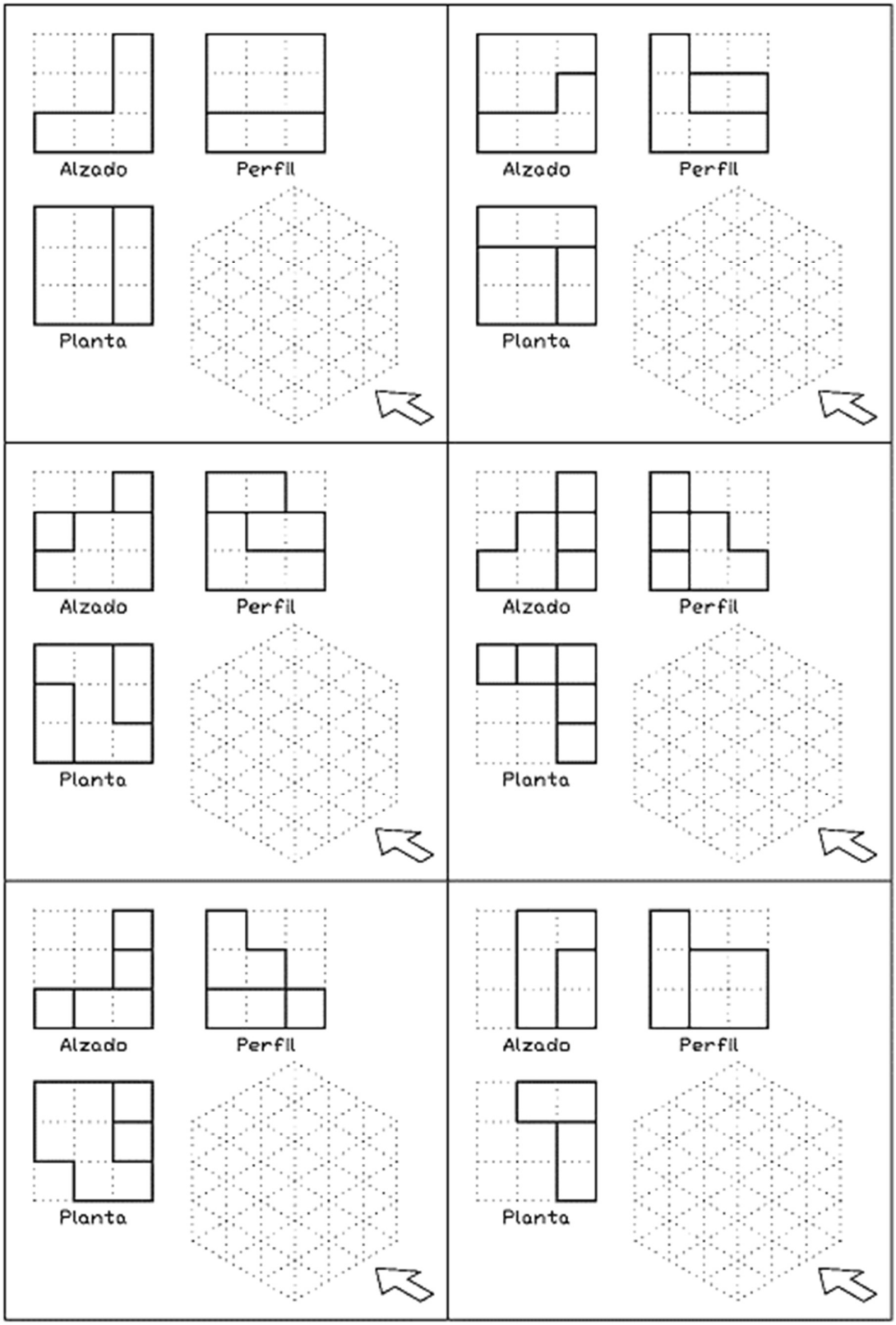
Alzado
Perfil
Planta
Alzado

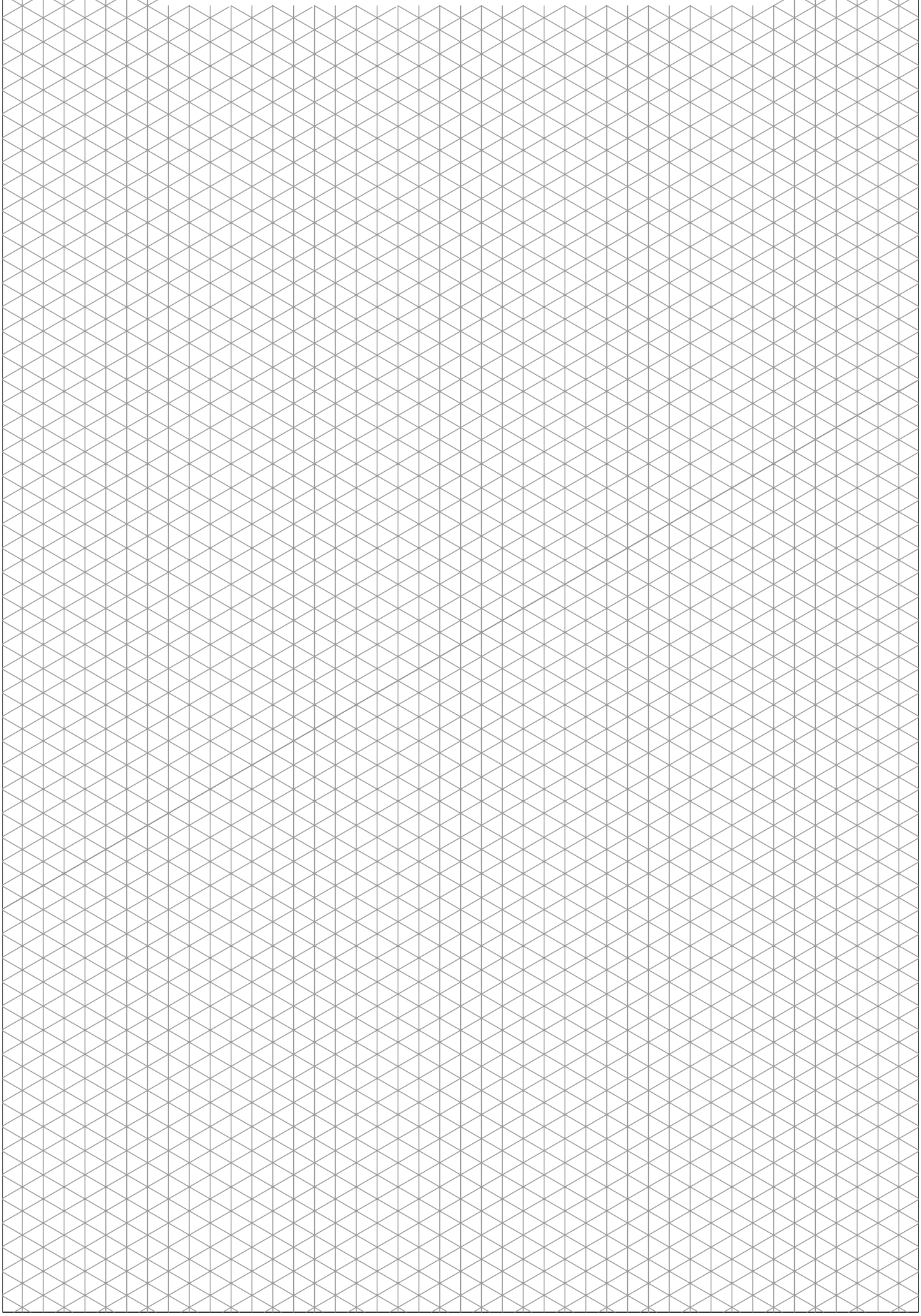

Perfil
Planta
Alzado
Perfil
Planta
Alzado
Perfil
Planta
Alzado
Perfil
Planta
Alzado
Perfil
Planta